Bio 121 999 F/10 **Practice Exam 2**

Here is a set of practice questions for Exam #2. The exam will cover lecture sets 5-9 (material from text chapters 4, 5, 7, 8, 11, 12).

1. Which of the following is not found in a prokaryotic cell?

a. DNA
b. Cell wall
c. Plasma membrane
d. Ribosomes
e. Endoplasmic reticulum

2. All but one of the following are found in both plant and animal cells. Which one is not?

a. Mitochondria
b. Nucleus
c. Chloroplasts
d. Ribosomes
e. Endoplasmic reticulum

3. Which of the following is a component of cilia and flagella?

a. Cell wall
b. Microtubules
c. Microfilaments
d. Intermediate filaments
e. Actin fibers

4. For any 3-d shape of length L:

a. Surface area is equal to L^2
b. Surface area is proportional to L^3
c. Volume is proportional to L^3
d. Volume is equal to L^2

5. As a cell or other object gets smaller, its surface area/volume ratio:

a. gets larger.
b. gets smaller.

6. The difference in size between you and your cells, in an absolute sense, is about:

a. 2 micrometers
b. 2 millimeters
c. 2 centimeters
d. 2 meters

7. The difference in size between you and your cells, in a relative sense, is roughly the same as the difference between you and: (don't get hung up on being exact here- just consider "orders of magnitude")

a. Earth ($1.3X10^7$ m) (12,742 km)
b. North America ($5x10^6$ m) (5000 km)
c. Missouri ($4.5x10^5$ m) (450 km)
d. Springfield ($1.3x10^4$ m) (13 km)

8. Which type of microscopy would be most useful for observing the surface features of a preserved cell?

a. Bright-field light
b. Phase contrast light
c. Confocal light
d. Transmission electron
e. Scanning electron

The next five questions refer to the list below. Match the function with the appropriate structure. Answers may be used more than once.

a. ribosome
b. mitochondrion
c. cell membrane
d. endoplasmic reticulum
e. microtubules

9. catalyzes protein synthesis.
10. site of endocytosis.
11. continuous with nuclear membrane.

12. Which is evidence for an endosymbiotic origin of mitochondria?

a. chemiosmosis
b. electron transport
c. mitochondrial DNA
d. ATP synthase
e. Kreb's cycle

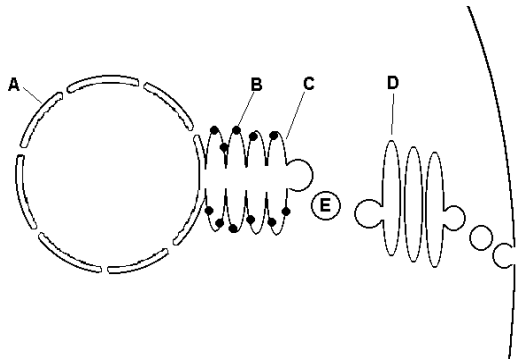

The next five questions are based on the diagram below. Choose the letter indicating the appropriate structure from the diagram. Answers may be used more than once.

13. endoplasmic reticulum
14. nuclear envelope
15. Golgi apparatus
16. Ribosome

17. Energy use by cells results largely from active transport of:

a. Mg++ in and Cl- out
b. Cl- in and Mg++ out
c. Na+ out and Cl- in
d. Na+ out and K+ in

18. If a red blood cell is placed in a hypertonic solution, the cell will:

a. shrink.
b. swell and burst.
c. swell until restrained by the cell wall.
d. not change in volume.

19. Water moves toward:

a. higher solute concentration
b. lower water concentration
c. lower solute concentration
d. both a & b

20. In the most general sense, a molecule that is "reduced" is one that has:

a. gained an oxygen.
b. lost an electron.
c. gained an electron.
d. lost an oxygen.

Indicate appropriate structure on diagram below. Answers may be used more than once.

21. electron transport chain
22. pyruvate
23. NADH
24. Kreb's cycle
25. ATP

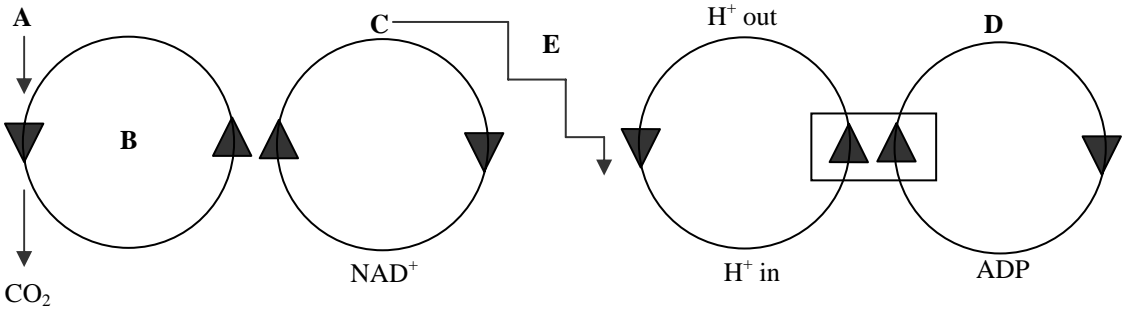

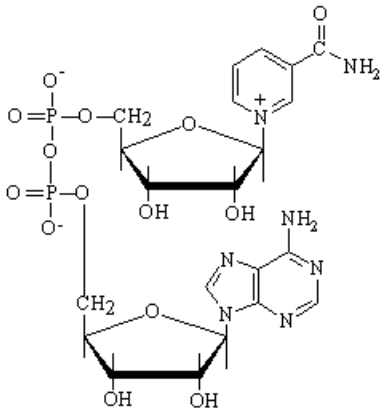

26. The molecule diagrammed above is:

a. ATP
b. ADP
c. AMP
d. NAD^+
e. NADH

27. Comparing anaerobic and aerobic metabolism in muscle, aerobic metabolism has potentially:

a. greater efficiency and greater power.
b. greater efficiency but lower power.
c. lower efficiency and lower power.
d. lower efficiency but greater power.

28. Anaerobic metabolism is less efficient than respiration, meaning that:

a. ATP can't be made as rapidly
b. more oxygen is needed
c. fewer ATP are made per glucose
d. both a and b
e. both a and c

29. A champion weight lifter would probably have unusually high concentrations of the enzymes of:

a. Kreb's cycle
b. glycolysis

30. Chemical reactions that transfer phosphate directly to ATP from another molecule (such as phosphenolpyruvate) are called:

a. substrate-level phosphorylation.
b. oxidative phosphorylation.
c. redox reactions.
d. hydrolysis.

31. Kreb's cycle occurs in the:

a. cytoplasm
b. ribosomes
c. cell nucleus
d. mitochondrial matrix

32. The most important contribution of the Kreb's cycle to the overall mechanism of ATP production in an aerobic cell is:

a. substrate level phosphorylation.
b. pumping H+ across the inner mitochondrial membrane..
c. reduction of NAD+ to NADH.
d. all of the above

33. The main role of the electron transport chain in the mitochondrion is:

a. substrate level phosphorylation.
b. pumping H+ across the inner mitochondrial membrane.
c. reduction of NAD+ to NADH.
d. CO_2 production.
e. all of the above

34. The role of oxygen in metabolic respiration is to act as a(an):

a. enzyme.
b. reducing agent.
c. oxidizing agent.
d. electron acceptor.
e. both c and d.

35. The metabolic function of the fermentation of pyruvate to lactate is:

a. production of lactate for the Kreb's cycle.
b. oxidation of NADH to NAD+.
c. oxidation of NAD+ to NADH.
d. proton pumping.
e. all of the above.

36. Cyanide acts as a metabolic poison because it blocks:

a. glycolysis
b. pyruvate fermentation
c. glucose uptake
d. Na/K transport
e. electron transport

37. The energy for ATP synthase is derived from a:

a. pH gradient
b. proton gradient
c. hydrogen ion gradient
d. all of the above.

38. The transfer of light energy to chemical reactions begins with the process called:

a. chemiosmosis
b. carbon fixation
c. photooxidation
d. proton pumping
e. hydrolysis

39. What happens in photooxidation?

a. An image is produced.
b. Heat is transferred to sugar.
c. An electron gains energy.
d. Oxygen binds to the chlorophyll.
e. Combustion begins.

40. Plants are green because green light:

a. has the longest wavelengths.
b. has the highest energy per photon.
c. is not absorbed by the pigments.
d. is most useful for photosynthesis.

41. The light reactions of photosynthesis supply the Calvin cycle with:

a. light
b. CO_2
c. H_2O
d. ATP
e. sugar

42. NADPH in chloroplasts is used in:

a. electron transport for ATP synthesis.
b. biosynthesis (Calvin cycle).
c. pyruvate transport.
d. photooxidation.
e. autolysis

43. The production of carbohydrate occurs during (the)

a. Calvin cycle
b. electron transport
c. chemiosmosis
d. light reactions

44. C4 photosynthesis:

a. is less energy efficient than C3
b. is more water efficient than C3
c. separates CO_2 fixation and Calvin cycle
d. utilizes PEP carboxylase
e. all of the above

45. Pineapple plants utilize CAM. Therefore a pineapple plant must:

a. lack stomates
b. open stomates at night
c. open stomates during the day
d. keep stomates constantly open

46. The genetic information in cells consists of the sequential arrangement of:

a. amino acids in proteins.
b. nucleotides in nucleic acids.
c. monosaccharides in polysaccharides.
d. fatty acids in triglycerides.
e. carbon atoms in hydrocarbons.

47. The purpose of the genetic message is to direct the synthesis of:

a. amino acids.
b. nucleotides.
c. proteins.
d. carbohydrates.
e. lipids.

48. The sense strand (=template strand) of the DNA is the pattern for making:

a. proteins.
b. the antisense strand.
c. both a and b.

49. If you have a 3-letter alphabet and make words which are 4 letters long, how many unique words can you make? (Use the rule...X different letters taken Y at a time makes X^Y different words)

a. 3
b. 6
c. 16
d. 64
e. 81

50. The correspondence between codons and amino acids (GAA means glutamate, GCG means alanine, et cetera) is called the:

a. double helix.
b. genetic information.
c. genetic program.
d. genetic code.
e. nucleotide sequence.

51. The two elemental symbols (bits: 0,1) used by binary digital computers are analogous to _____ in the genetic code.

a. nucleotides
b. codons
c. amino acids
d. tRNA's
e. genes

52. The fact that that adenine and thymine are always present in equal amounts in DNA is explained by:

a. alternation of phosphate and sugar.
b. the helical structure of DNA.
c. the presence of deoxyribose.
d. complementary base-pairing.

53. The pairing of nucleotides between the two strands of DNA is specific because of hydrogen bonds between the:

a. phosphate groups.
b. ribose sugars.
c. amino acids.
d. water molecules.
e. nitrogenous bases.

54. The successive bases in a single DNA strand are held together by:

a. covalent bonds between phosphates.
b. covalent bonds between phosphate and deoxyribose.
c. covalent bonds between bases.
d. hydrogen bonds between phosphates.
e. hydrogen bonds between bases.

55. The 5' and 3' ends of a single DNA strand refer to the positions of carbon atoms in the:

a. nitrogenous base.
b. phosphate group.
c. deoxyribose sugar.
d. ribose sugar .

56. A molecule of DNA can be replicated because the two strands are:

a. identical.
b. reversed.
c. mirror images.
d. complementary.

57. DNA synthesis on the lagging strand:

a. proceeds in the opposite direction as the leading strand.
b. is primed with short lengths of RNA.
c. occurs in short lengths called Okazaki fragments.
d. all of the above.
e. only leading strand is synthesized.

58. RNA differs from DNA in that RNA usually:

a. is single stranded.
b. is made of nucleotides.
c. includes the nucleotide "A".
d. includes the nucleotide "C".
e. includes phosphate.

59. The role of a transfer RNA molecule (tRNA) is to:

a. bind a particular kind of amino acid.
b. recognize a codon on the messenger RNA.
c. all of the above.
d. none of the above.

60. The role of ribosomal RNA (rRNA) is to:

a. bind a particular kind of amino acid
b. form part of the ribosome
c. recognize each codon
d. link the Okazaki fragments
e. all of the above

61. The roles of RNA include:

a. structural component of ribosomes.
b. transfer of amino acids to ribosomes.
c. processing of mRNA transcripts.
d. all of the above.

62. After RNA processing, the edited mRNA molecule:

a. is shorter.
b. has a GTP cap.
c. lacks introns.
d. has a poly-adenosine tail.
e. all of the above.

63. Which feature is thought to facilitate the evolution of new proteins by permitting the mixing and matching of functional domains?

a. histones
b. exons and introns
d. hydrogen bonding
c. antiparallel strands
e. semiconservative replication

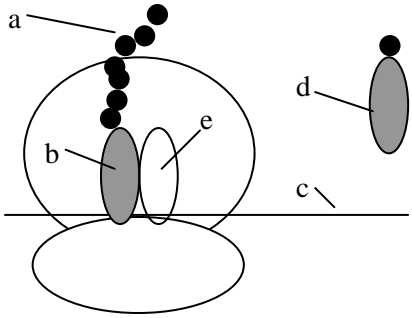

Answer the next 5 questions by choosing the appropriate labels from the diagram below:

64. a-site
65. peptide
66. mRNA
67. peptidyl-tRNA
68. aminoacyl-tRNA

69. Which of the following is not directly involved in translation?

a. mRNA
b. DNA
c. tRNA
d. ribosomes
e. amino acids

70. "Recognition" of the codons on the mRNA involves their binding to:

a. anticodons on the ribosome.
b. genes on the DNA.
c. phosphates on the ribosome.
d. anticodons on the tRNA's
e. ribose on the polypeptide.

71. During translation, which of the following individual structures would be recycled (used over and over)?

a. messenger RNA molecule
b. ribosome
c. transfer RNA molecule
d. all of the above
e. none of the above

Key for Practice Exam 2

1 E	15 D	29 B	43 A	57 D
2 C	16 B	30 A	44 E	58 A
3 B	17 D	31 D	45 B	59 C
4 C	18 A	32 C	46 B	60 B
5 A	19 D	33 B	47 C	61 D
6 D	20 C	34 E	48 C	62 E
7 C	21 E	35 B	49 E	63 B
8 E	22 A	36 E	50 D	64 E
9 A	23 C	37 D	51 A	65 A
10 C	24 B	38 C	52 D	66 C
11 D	25 D	39 C	53 E	67 B
12 C	26 D	40 C	54 B	68 D
13 C	27 B	41 D	55 C	69 B
14 A	28 C	42 B	56 D	70 D
				71 D