Other review questions are provided at the end of the text chapters. There are a few questions at the end here over material we have not covered (46, 47, 48, 49). Don't worry about those.

1. Which of the following is not found in a prokaryotic cell?

a. DNA
b. Cell wall
c. Plasma membrane
d. Ribosomes
e. Endoplasmic reticulum

2. All but one of the following are found in both plant and animal cells. Which one is not?

a. Mitochondria
b. Nucleus
c. Chloroplasts
d. Ribosomes
e. Endoplasmic reticulum

3. Which of the following is a component of cilia and flagella?

a. Cell wall
b. Microtubules
c. Microfilaments
d. Intermediate filaments
e. Actin fibers

4. For any 3-d shape of length L:

a. Surface area is equal to L^2
b. Surface area is proportional to L^3
c. Volume is proportional to L^3
d. Volume is equal to L^2

5. As a cell or other object gets smaller, its surface area/volume ratio:

a. gets larger.
b. gets smaller.

6. The difference in size between you and your cells, in an absolute sense, is about:

a. 2 micrometers
b. 2 millimeters
c. 2 centimeters
d. 2 meters

7. The difference in size between you and your cells, in a relative sense, is roughly the same as the difference between you and: (don't get hung up on being exact here- just consider "orders of magnitude")

a. Earth ($1.3X10^7$ m) (12,742 km)
b. North America ($5x10^6$ m) (5000 km)
c. Missouri ($4.5x10^5$ m) (450 km)
d. Springfield ($1.3x10^4$ m) (13 km)

8. Which type of microscopy would be most useful for observing the surface features of a preserved cell?

a. Bright-field light
b. Phase contrast light
c. Confocal light
d. Transmission electron
e. Scanning electron

The next five questions refer to the list below. Match the function with the appropriate structure. Answers may be used more than once.

a. ribosome
b. mitochondrion
c. cell membrane
d. endoplasmic reticulum
e. microtubules

9. catalyzes protein synthesis.
10. site of endocytosis.
11. continuous with nuclear membrane.

12. Which is evidence for an endosymbiotic origin of mitochondria?

a. chemiosmosis
b. electron transport
c. mitochondrial DNA
d. ATP synthase
e. Kreb's cycle

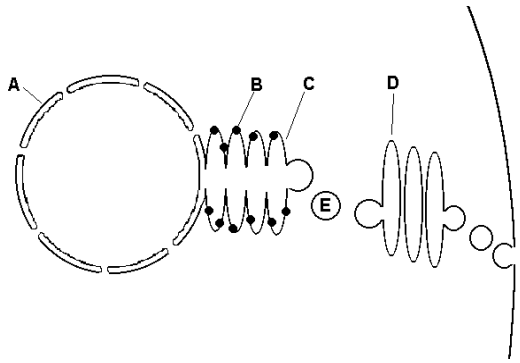

The next five questions are based on the diagram below. Choose the letter indicating the appropriate structure from the diagram. Answers may be used more than once.

13. endoplasmic reticulum
14. nuclear envelope
15. Golgi apparatus
16. Ribosome

17. Energy use by cells results largely from active transport of:

a. Mg++ in and Cl- out
b. Cl- in and Mg++ out
c. Na+ out and Cl- in
d. Na+ out and K+ in

18. If a red blood cell is placed in a hypertonic solution, the cell will:

a. shrink.
b. swell and burst.
c. swell until restrained by the cell wall.
d. not change in volume.

19. Water moves toward:

a. higher solute concentration
b. lower water concentration
c. lower solute concentration
d. both a & b

20. In the most general sense, a molecule that is "reduced" is one that has:

a. gained an oxygen.
b. lost an electron.
c. gained an electron.
d. lost an oxygen.

Indicate appropriate structure on diagram below. Answers may be used more than once.

21. electron transport chain
22. pyruvate
23. NADH
24. Kreb's cycle
25. ATP

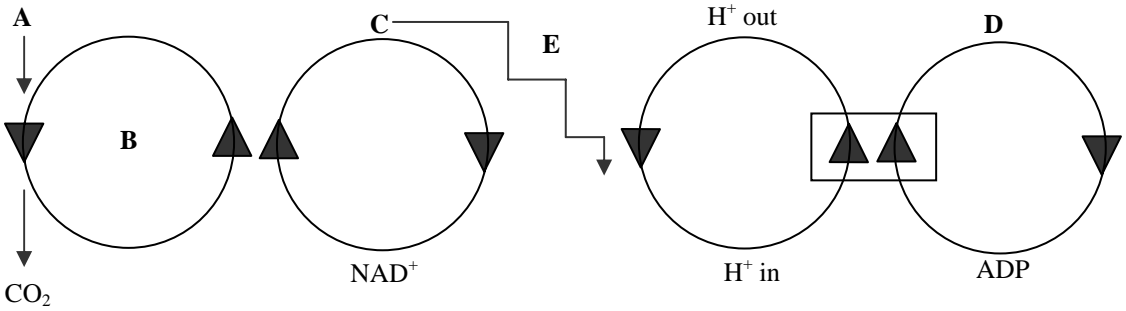

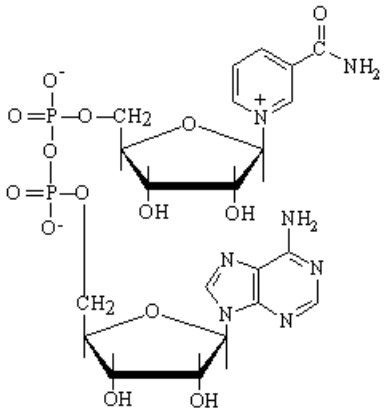

26. The molecule diagrammed above is:

a. ATP
b. ADP
c. AMP
d. NAD^+
e. NADH

27. Comparing anaerobic and aerobic metabolism in muscle, aerobic metabolism has potentially:

a. greater efficiency and greater power.
b. greater efficiency but lower power.
c. lower efficiency and lower power.
d. lower efficiency but greater power.

28. Anaerobic metabolism is less efficient than respiration, meaning that:

a. ATP can't be made as rapidly
b. more oxygen is needed
c. fewer ATP are made per glucose
d. both a and b
e. both a and c

29. A champion weight lifter would probably have unusually high concentrations of the enzymes of:

a. Kreb's cycle
b. glycolysis

30. Chemical reactions that transfer phosphate directly to ATP from another molecule (such as phosphenolpyruvate) are called:

a. substrate-level phosphorylation.
b. oxidative phosphorylation.
c. redox reactions.
d. hydrolysis.

31. Kreb's cycle occurs in the:

a. cytoplasm
b. ribosomes
c. cell nucleus
d. mitochondrial matrix

32. The most important contribution of the Kreb's cycle to the overall mechanism of ATP production in an aerobic cell is:

a. substrate level phosphorylation.
b. pumping H+ across the inner mitochondrial membrane..
c. reduction of NAD+ to NADH.
d. all of the above

33. The main role of the electron transport chain in the mitochondrion is:

a. substrate level phosphorylation.
b. pumping H+ across the inner mitochondrial membrane.
c. reduction of NAD+ to NADH.
d. CO_2 production.
e. all of the above

34. The role of oxygen in metabolic respiration is to act as a(an):

a. enzyme.
b. reducing agent.
c. oxidizing agent.
d. electron acceptor.
e. both c and d.

35. The metabolic function of the fermentation of pyruvate to lactate is:

a. production of lactate for the Kreb's cycle.
b. oxidation of NADH to NAD+.
c. oxidation of NAD+ to NADH.
d. proton pumping.
e. all of the above.

36. Cyanide acts as a metabolic poison because it blocks:

a. glycolysis
b. pyruvate fermentation
c. glucose uptake
d. Na/K transport
e. electron transport

37. The energy for ATP synthase is derived from a:

a. pH gradient
b. proton gradient
c. hydrogen ion gradient
d. all of the above.

38. The transfer of light energy to chemical reactions begins with the process called:

a. chemiosmosis
b. carbon fixation
c. photooxidation
d. proton pumping
e. hydrolysis

39. What happens in photooxidation?

a. An image is produced.
b. Heat is transferred to sugar.
c. An electron gains energy.
d. Oxygen binds to the chlorophyll.
e. Combustion begins.

40. Plants are green because green light:

a. has the longest wavelengths.
b. has the highest energy per photon.
c. is not absorbed by the pigments.
d. is most useful for photosynthesis.

41. The light reactions of photosynthesis supply the Calvin cycle with:

a. light
b. CO_2
c. H_2O
d. ATP
e. sugar

42. NADPH in chloroplasts is used in:

a. electron transport for ATP synthesis.
b. biosynthesis (Calvin cycle).
c. pyruvate transport.
d. photooxidation.
e. autolysis

43. The production of carbohydrate occurs during (the)

a. Calvin cycle
b. electron transport
c. chemiosmosis
d. light reactions

44. C4 photosynthesis:

a. is less energy efficient than C3
b. is more water efficient than C3
c. separates CO_2 fixation and Calvin cycle
d. utilizes PEP carboxylase
e. all of the above

45. Pineapple plants utilize CAM. Therefore a pineapple plant must:

a. lack stomates
b. open stomates at night
c. open stomates during the day
d. keep stomates constantly open

46. Which of the following terms would apply to a chemical messenger that diffused a short distance from its source to its receptor?

a. Endocrine
b. Hormone
c. Paracrine
d. Relay
e. Kinase

47. G-proteins generally act as:

a. primary receptors
b. second messengers
c. protein kinases
d. enzyme activators

48. A G-protein is inactivated when it hydrolyzes:

a. the receptor
b. the target protein
c. the signal molecule
d. guanosine triphosphate
e. adenosine triphosphate

49. An endocrine that binds intracellular receptors and controls gene expression is:

a. adenyl cyclase
b. epinephrine
c. estrogen
d. rubisco
e. GTP

50. The most common covalent modification of an enzyme to control its activity would be catalyzed by a:

a. steroid hormone
b. adenyl cyclase
c. protein kinase
d. calcium ion

Key for Practice Exam 2

1 E	11 D	21 E	31 D	41 D
2 C	12 C	22 A	32 C	42 B
3 B	13 C	23 C	33 B	43 A
4 C	14 A	24 B	34 E	44 E
5 A	15 D	25 D	35 B	45 B
6 D	16 B	26 D	36 E	46 C
7 C	17 D	27 B	37 D	47 D
8 E	18 A	28 C	38 C	48 D
9 A	19 D	29 B	39 C	49 C
10 C	20 C	30 A	40 C	50 C